Unit 2

A

1 Complete.

a 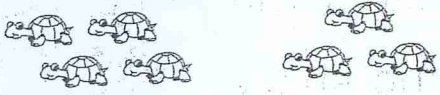

☐ plus ☐ = ☐

b 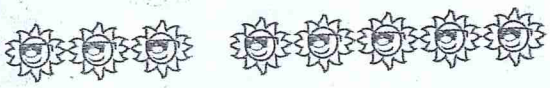

☐ plus ☐ = ☐

c 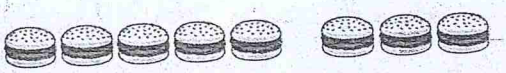

☐ plus ☐ = ☐

d 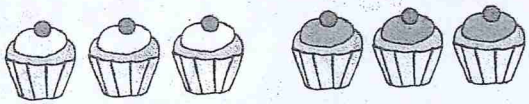

☐ plus ☐ = ☐

e 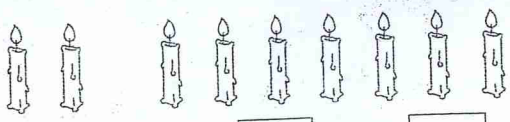

☐ plus ☐ = ☐

B

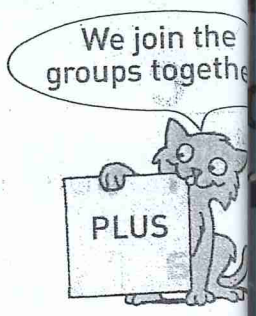

1 Write the numeral for:

a 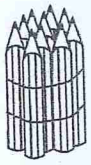 ☐

b 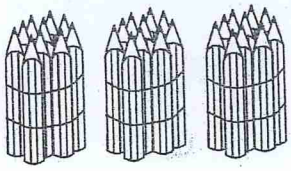 ☐

c 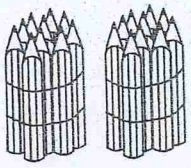 ☐

d 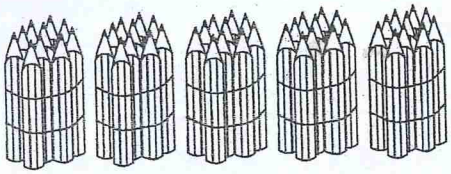 ☐

e 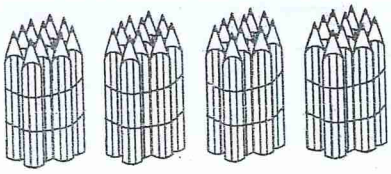 ☐

C

1 Draw a line of symmetry.

a

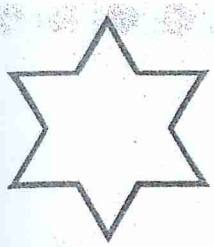

b

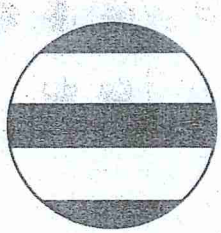

c

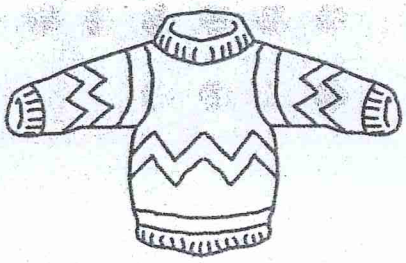

d

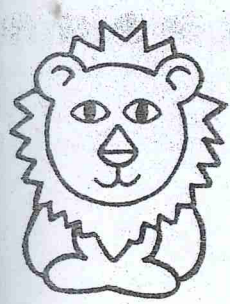

e

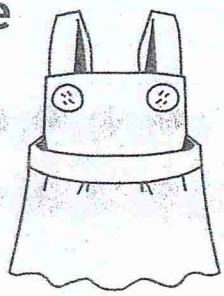

f

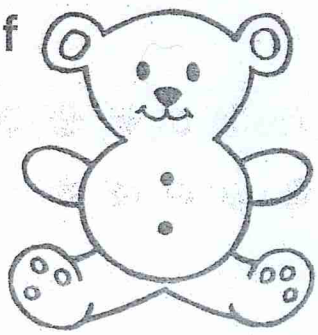

D

1 Colour the objects that have the same mass.

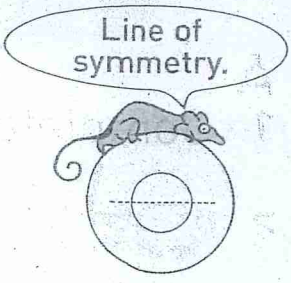

a

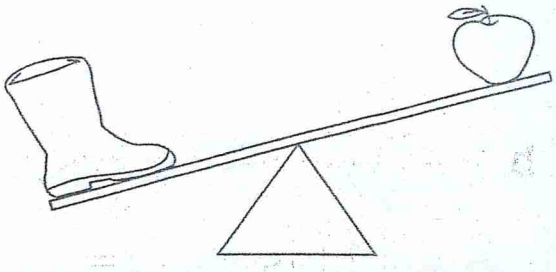

b

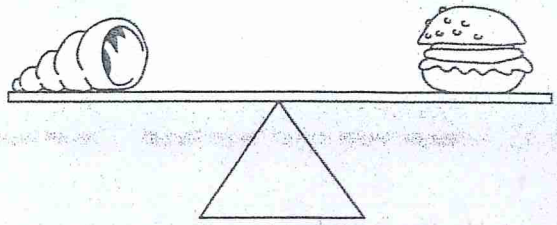

c

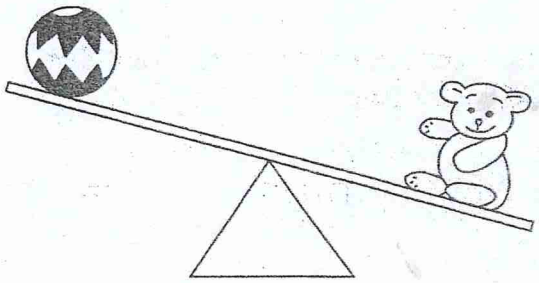

d

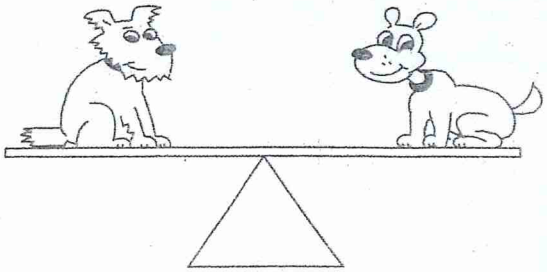